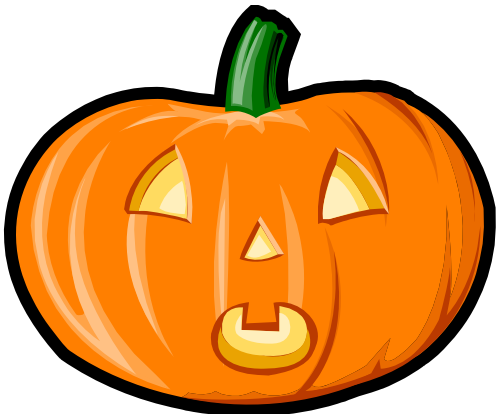

How Many?

12 – 17

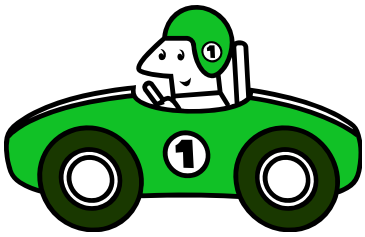

12

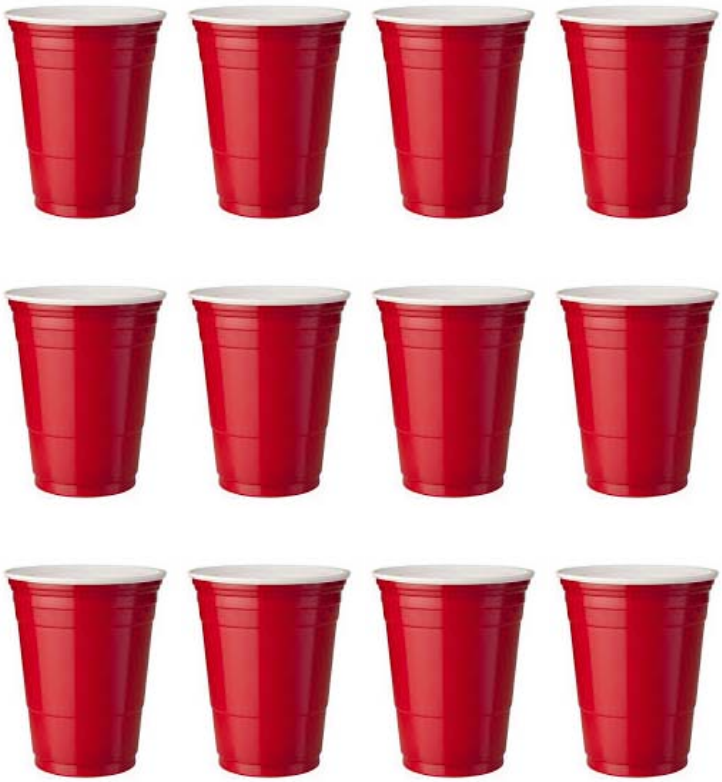

I see twelve cups.

13

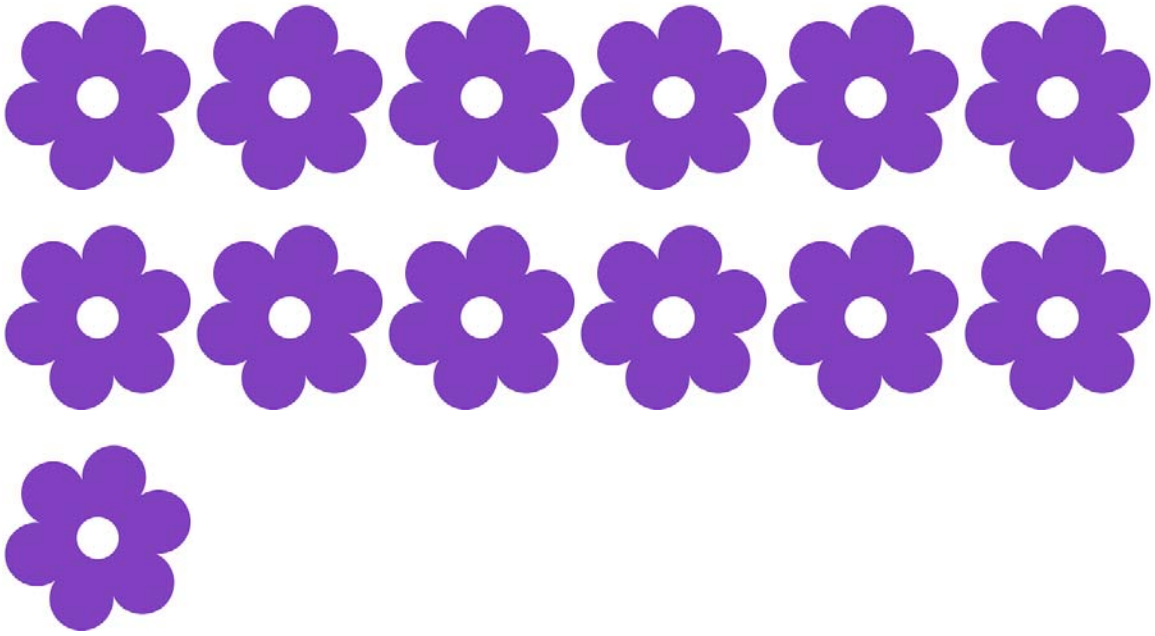

I see thirteen flowers.

14

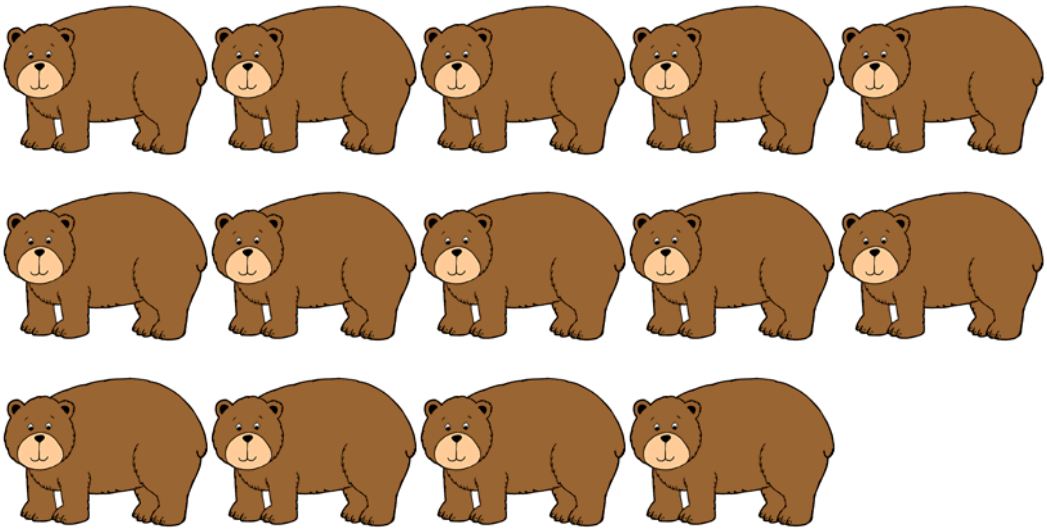

I see fourteen bears.

15

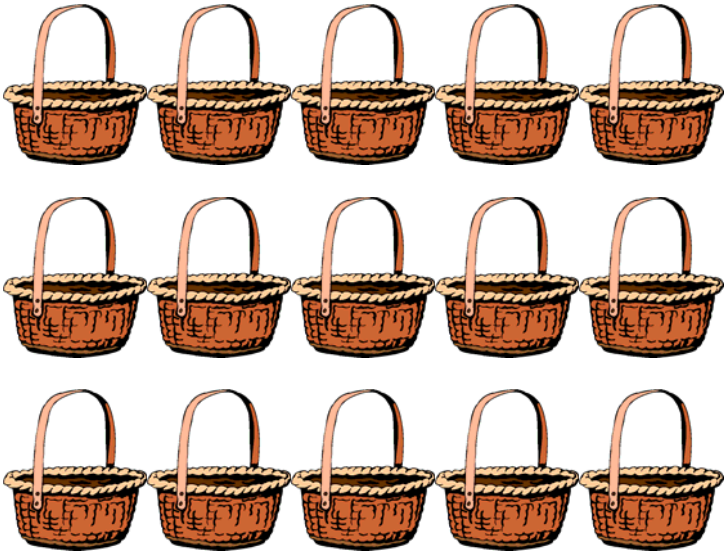

I see fifteen baskets.

16

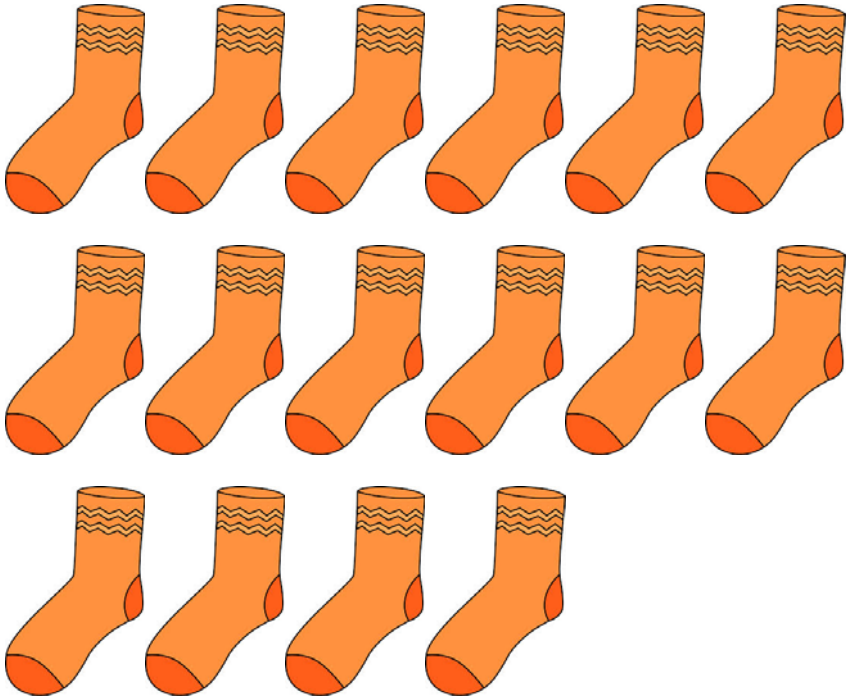

I see sixteen socks.

17

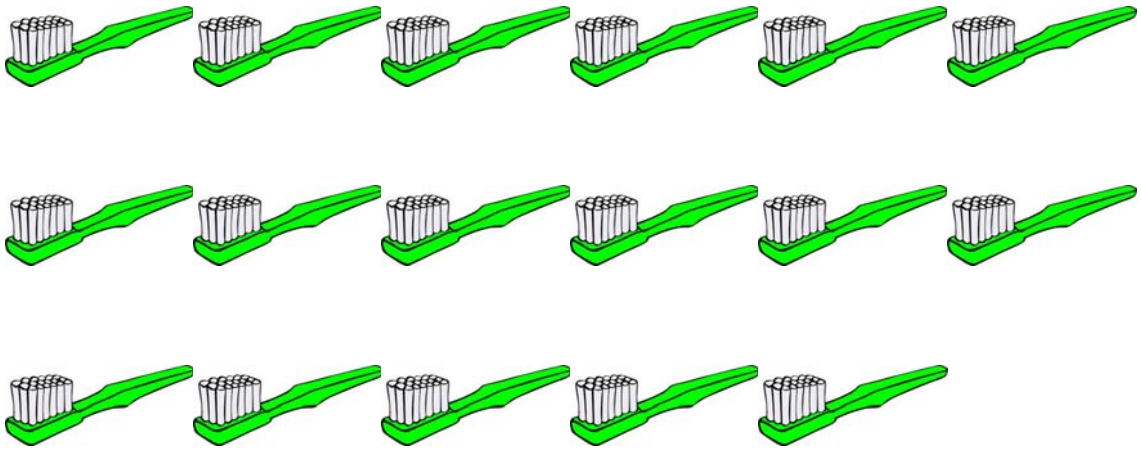

I see seventeen

toothbrushes.

12 13 14

15 16 17

I can count to 17.

Key Words

twelve

thirteen

fourteen

fifteen

sixteen

seventeen

Draw a line: Numbers

12 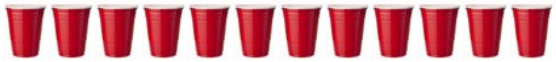

13

14

15 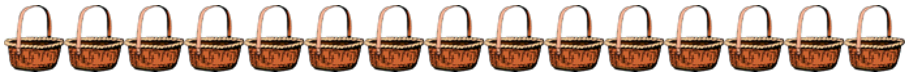

16 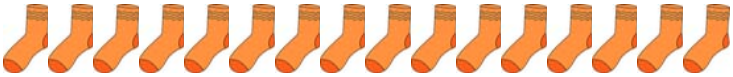

17 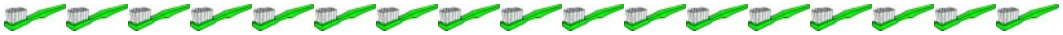

Draw a line: Numbers

12 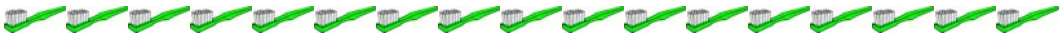

13 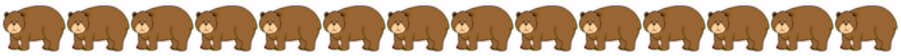

14 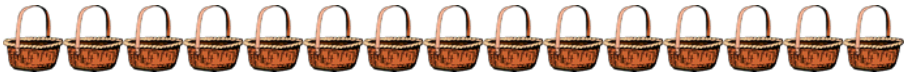

15 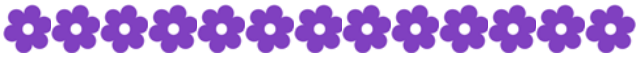

16 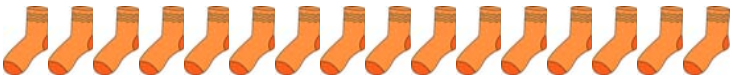

17 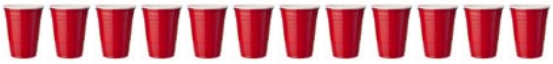

Draw a line: Numbers

12	12
13	13
14	14
15	15
16	16
17	17

Draw a line: Numbers

12	16
13	15
14	12
15	17
16	14
17	13

Draw a line: Numbers

12	twelve
13	thirteen
14	fourteen
15	fifteen
16	sixteen
17	seventeen

Draw a line: Numbers

12	seventeen
13	fifteen
14	thirteen
15	sixteen
16	twelve
17	fourteen

Draw a line: Numbers

twelve 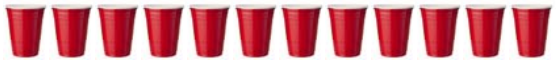

thirteen

fourteen

fifteen

sixteen 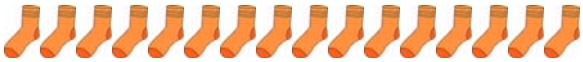

seventeen 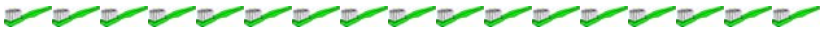

Draw a line: Numbers

twelve

thirteen

fourteen

fifteen

sixteen

seventeen